Grade 2

For each time, you need to either draw in the hands or write the time.

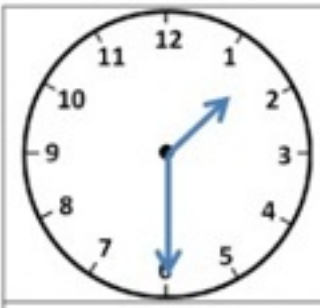	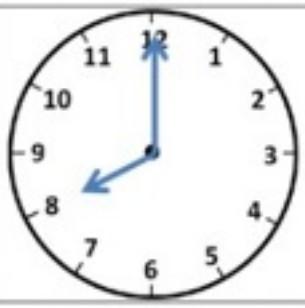	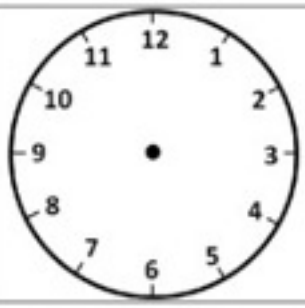	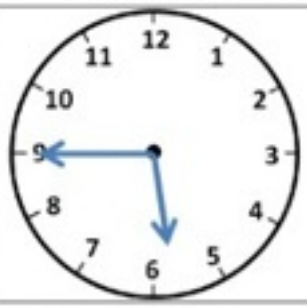
Half past 1		Quarter past 7	
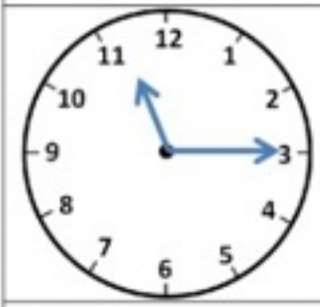	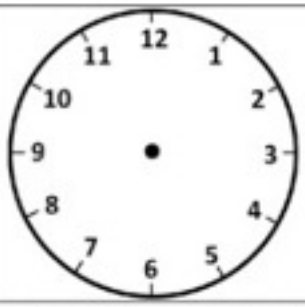	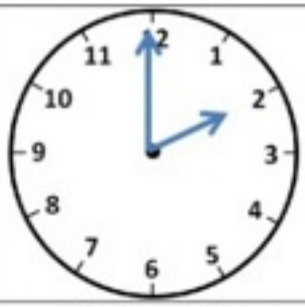	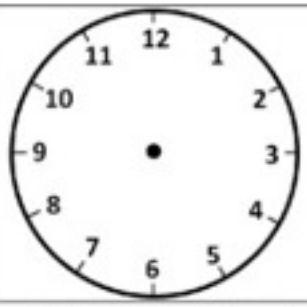
	Half past 12		Quarter to 3
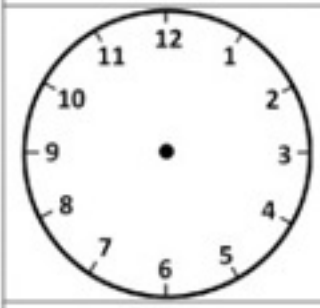	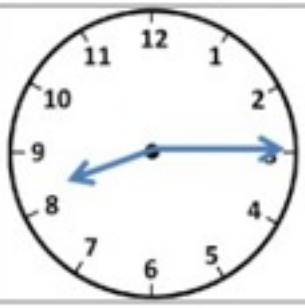	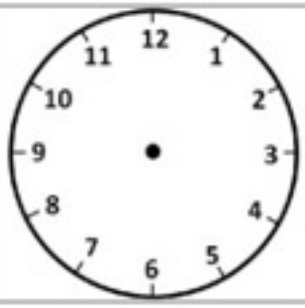	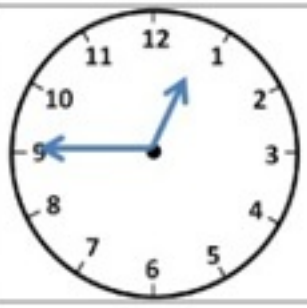
Half past 9		Quarter to 2	
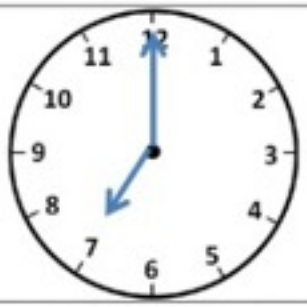	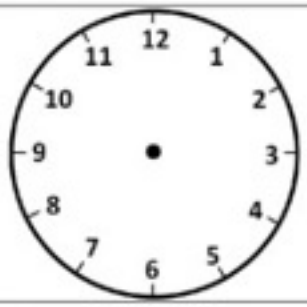	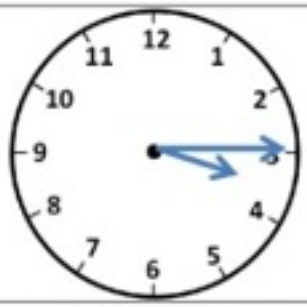	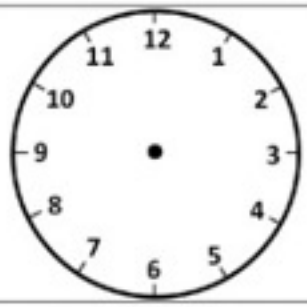
	Half past 3		Quarter to 10

Grade 3

What Time Is It ?

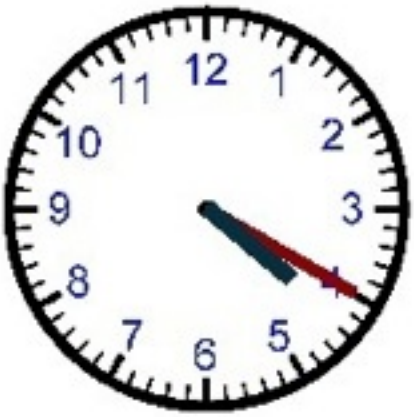

_____

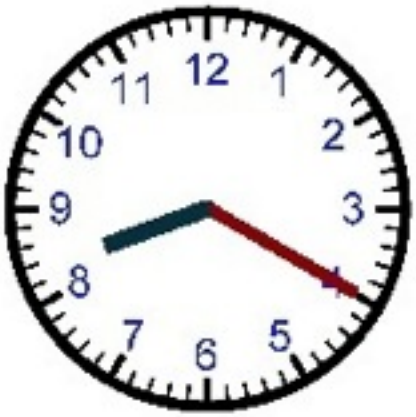

_____

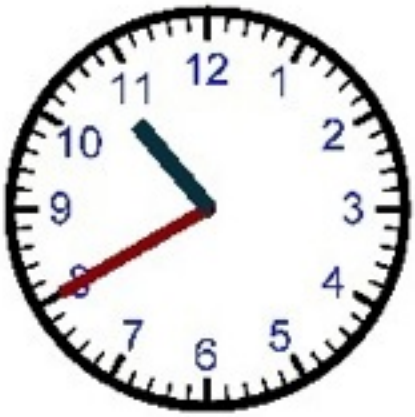

_____

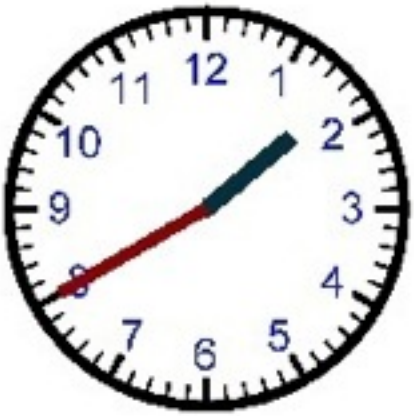

_____

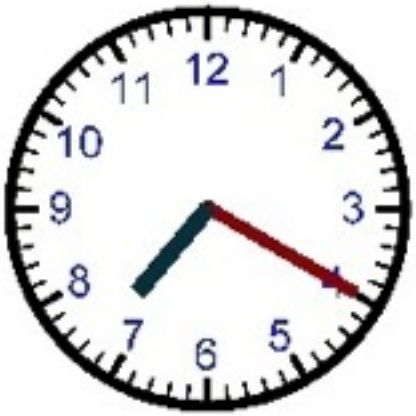

_____

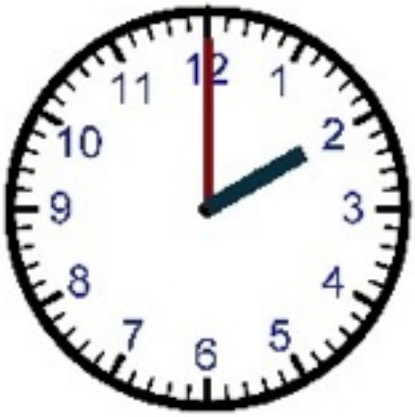

_____

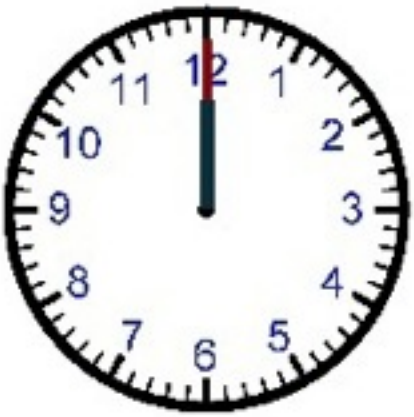

_____

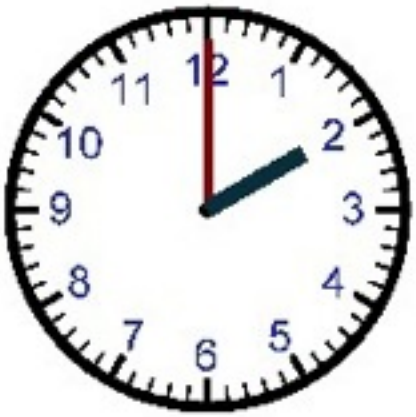

_____

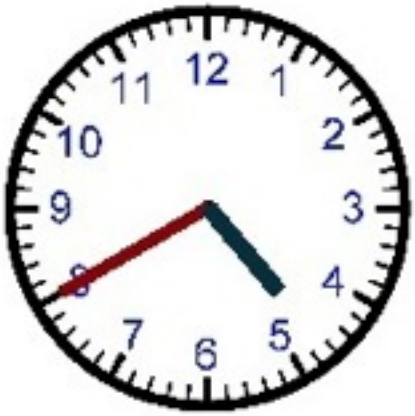

_____